TRIBHUVAN UNIVERSITY
INSTITUTE OF ENGINEERING
Examination Control Division
2079 Baishakh

Exam.	Back		
Level	BE	Full Marks	80
Programme	BCE	Pass Marks	32
Year / Part	III / I	Time	3 hrs.

Subject: - Water Supply Engineering *(CE 605)*

- ✓ Candidates are required to give their answers in their own words as far as practicable.
- ✓ *Attempt All questions.*
- ✓ *The figures in the margin indicate Full Marks.*
- ✓ *Assume suitable data if necessary.*

1. Recommend a neat sketch of a schematic diagram for a rural water supply scheme in Terai area of Nepal showing its components with their functions. [4]

2. What are the various sources of water used in water supply schemes? Discuss their merits and demerits from quality and quantity point of view. [6]

3. Baseline survey of a newly developing rural municipality in 2021 AD has the following information:

   Populations = 6000 with annual growth rate of 2%; No of cows = 3050; No. of buffalos = 2000; No. of goats = 2500; No. of ducks = 1000; No of chickens = 6000; No of rural municipality = 1 and no of students in a school = 150 boarders and 1500 day scholars.

   Neglecting the fire demand, calculate water demand of the area considering a base period of 3 and design period of 20 years. [8]

4. a) What are E-coil? Are they harmful to human being? Why and how is their presence tested in water for drinking purposes? [4]

   b) Total hardness value obtained from the complete analysis of a water sample is found to be 400 ppm. The analysis further showed that the concentrations of the calcium and magnesium cat-ions causing hardness found to be equal. If value of carbonate hardness is 150 ppm, calculate

      (i) The concentration of calcium and magnesium,

      (ii) The value of total alkalinity in ppm and the value of NCH. [4]

5. What are the points to be considered for the selection of site for intake? With a neat sketches, describe the construction of river intake. [8]

6. a) Explain the theory of filtration and its limitations. [8]

   b) Determine the size of a rectangular sedimentation tank having its length as twice of its width to settle the particles with settling velocity of 0.2 mm/sec with a settling period of 3 hours to treat a water for population of 25000 with a peak allowance of 110 lpcd. Draw neat sketch including all dimensions. [8]

   c) Discuss the factors affecting disinfection. Calculate the quantity of bleaching powder required per day for disinfecting 5 ML per day. The does of chlorine has to be 0.6 ppm and the bleaching powder contains 30% of available chlorine. [8]

7. a) Describe briefly on the type and the suitability of distribution layout system with their pros and cons. Also recommend key improvements over traditional layout system. [8]

b) Determine the capacity of a service reservoir of diameter 30m for a town having 1,00,000 populations with peak per capita water demand of 110 liters/day. The water demand is to be fulfilled by a river flowing under gravity by a continuous system. The variations of the demand are as follows.

Time (hours)	05-07	07-12	12-17	17-19	19-05
Demand(%)	25	30	15	20	10

Also determine the water level in the tank at 12 hrs. [8]

8. Why pipe joints are required? Describe collar joint with neat sketch. [1+2]

9. Describe cutoff valve and reflux valve with necessary sketches. [3]

***

TRIBHUVAN UNIVERSITY
INSTITUTE OF ENGINEERING
Examination Control Division
2078 Kartik

Exam.	Back		
Level	BE	Full Marks	80
Programme	BCE	Pass Marks	32
Year / Part	III / I	Time	3 hrs.

Subject: - Water Supply Engineering *(CE 605)*

- ✓ Candidates are required to give their answers in their own words as far as practicable.
- ✓ *Attempt **All** questions.*
- ✓ *The figures in the margin indicate **Full Marks**.*
- ✓ *Assume suitable data if necessary.*

1. Draw the schematic flow diagram of gravity water supply system for rural area and briefly describe major objectives of each component. [4]

2. List out the major sources of water with respect to quantity and quality. Briefly describe them with examples. What are the key factors to be considered while selecting a water source? [3+3]

3. Estimate the total water requirement for rural village for the year 2092 BS by forecasting the population by incremental increase method with the following Census data. [8]

Year (BS)	2018	2028	2038	2048	2058	2068
Population	7200	8100	9300	11000	13000	16000

There are 3 school (350 days and 50 boarder scholars), livestock (5000 chickens, 1500 goats and 60 cows), 2 health posts with 10 beds capacity and other offices with 100 staffs altogether. Neglect the fire demand for rural area.

4. a) Describe pathways of fecal oral disease transmission route with neat sketch. [4]

   b) What will be the MPN/100 ml, if 6 tubes for each diluted samples of 1.0 ml, 0.1 ml, 0.01 ml and 0.001 ml are taken and the no. of positive tubes are found to be 3, 4, 2 and 0 respectively in a multiple tube fermentation technique of coliform analysis? [4]

5. Illustrate and describe the spring intake arrangement. Describe its protection works with neat sketch and their components. [4+4]

6. a) In continuous flow settling tank of 15 m length, 4 m width and 2.5 m effective depth, what detention time would you recommend to remove 96% of particles having diameter of 0.015 mm and specific gravity 2.65 at 15°C. Does the tank is enough to remove 99% of particles having size 0.020 mm at same conditions? [8]

   b) Design and draw a neat sketch of a rapid sand filter for a community having 5000 number of persons. Assume necessary data with appropriate values. [8]

   c) Briefly describe the break point chlorination with sketch. What are the affecting factors in chlorination process? Discuss. [8]

7. a) Describe dead end system of water distribution system with a neat sketch. Also point out its merits and demerits. [4+4]

   b) A rural area has a design year demand of water 20000 liters per day. The demand is met by a continuous system of supply from a river source with measured safe yield of 0.25 lps. The consumption pattern is as follows: Estimate the capacity of the storage tank. What will be the water level in the tank at time of 10 if the cross section area of the tank is "A". [8]

Time (Hour)	5-7	7-12	12-17	17-19	19-5
Consumption	25	35	20	20	0

8. List out three commonly used materials for water supply pipe with their merits and demerits. [3]

9. What is break pressure tank? Describe it with a neat sketch. [1+2]

***

TRIBHUVAN UNIVERSITY
INSTITUTE OF ENGINEERING
Examination Control Division
2078 Bhadra

Exam.	Regular		
Level	BE	Full Marks	80
Programme	BCE	Pass Marks	32
Year / Part	III / I	Time	3 hrs.

Subject: - Water Supply Engineering *(CE 605)*

- ✓ Candidates are required to give their answers in their own words as far as practicable.
- ✓ *Attempt **All** questions.*
- ✓ *The figures in the margin indicate **Full Marks**.*
- ✓ *Assume suitable data if necessary.*

1. Enlist objectives of water supply system focusing for rural water supply in Nepal. Draw its schematic diagram mentioning components. [2+2]
2. Describe the selection criteria to choose a source of water supply? [4]
3. A survey was carried out in 2019 in rural area of Nepal and following data were obtained: Population = 4460, Offices = 3 nos, Day students = 654, boarding students = 145, Cows and buffaloes = 480, goats and pigs = 855. A 15% of net water demand is considered as compensation for loses and wastage. Estimate the total water demand for the scheme if base period is 2 years and design period is 20 years. Consider the annual population growth rate as 1.77%. [8]
4. a) Describe fecal-oral transmission route with a neat sketch. What are the preventive measures that can be adopted to avoid or break this route? [2+2]

   b) The total hardness of water is 160 mg/l and carbonate hardness is 70 mg/l. All the three bi-vallent metallic ions causing hardness are same. Determine the non-carbonate hardness, alkalinity and concentration of bi-vallent metallic ions. [4]
5. What is an intake? What are the functions of intake? Enlist the factors affecting the site selection of intake. [1+2+5]
6. a) Design the plain sedimentation tank for treating 4 MLD of water. Assume necessary data suitably. Sketch designed sedimentation tank with dimensions. [8]

   b) Propose the number and dimensions of a rapid sand filter for a town having population of 1,20,000 numbers. Assume average water supply rate as 120 lpcd with a filtration rate of 3000 lph/m^2 and length width ratio as 1.5. [8]

   c) Explains the forms of chlorination? What are the factors affecting chlorination? [6+2]
7. a) Which layout of distribution of water do you prefer for a haphazardly growing city of Nepal and why? With a neat sketch, enlist its advantages and disadvantages. How you can improve those layout with minimum works? [2+6]

   b) Determine the storage capacity of balancing reservoir by analytical method for 10 hours pumping (5 am to 10 am and 2 pm to 7 pm) and continuous water supply. The population of a city is 3 million has a water demand of 110 lpcd. The consumption pattern as follows: [8]

Time	5-10	10-14	14-19	19-22	22-25
Consumption	35	15	25	15	10

8. What are the requirements of a good pipe? Explain the expansion joint with a neat sketch. [2+2]
9. Why Break Pressure Tank is necessary in water supply scheme? Explain BPT with neat sketch. [4]

***

TRIBHUVAN UNIVERSITY
INSTITUTE OF ENGINEERING
Examination Control Division
2076 Chaitra

Exam.	Regular		
Level	BE	Full Marks	80
Programme	BCE	Pass Marks	32
Year / Part	III / I	Time	3 hrs.

Subject: - Water Supply Engineering *(CE 605)*

- ✓ Candidates are required to give their answers in their own words as far as practicable.
- ✓ *Attempt All questions.*
- ✓ *The figures in the margin indicate Full Marks.*
- ✓ *Assume suitable data if necessary.*

1. Draw a schematic diagram of typhical urban water system and briefly describe the function of each components. [4]

2. Differenciate deep and shallow well. Briefly describe the water characteristics of those wells. [4]

3. Calculate the design discharge for design year 2040 for Rural Municipality in Ilam District. the data collected in survey year 2020 is as below:

   Survey year population = 1600; Population growth rate = 2.3% per year; number of buffalos = 350; Number of cows = 500; Number of goats = 900; Number of chickens = 2500; Number of boarder students = 100; Number of day scholar students = 550; Number of offices = 5; Health post = 2 nos. [8]

4. a) Why examination of water is necessary? What are E-coli and coliform? How their presence are tested in water? [2+1+1]

   b) A water sample of 700 ml with pH 6 is mixed to another water sample of 500 ml with pH 8. What will be the pH of the mixture? [4]

5. What are the components of intake? Describe with the help of neat sketches a reservoir intake for an earth dam. [1+7]

6. a) Design a settling tank for a town having design year population of 41,600 numbers with a water supply rate of 120 lpcd. The detention period is expected as 4 hours, length width ratio as 4 and effective depth as 3.5 m. Also check for SOR and velocity. Sketch neat diagram with dimensions as designed. [8]

   b) Determine the size of slow sand filter for a present population of 15000 nos, design period = 20 yrs, annual population growth rate = 2.5%, water consumption = 45 lpcd, and also draw the section of slow sand filter. [5+3]

   c) Why high content of iron and manganese is objectionable in drinking water? List the methods of removal of iron and manganese from water. Describe briefly various methods commonly used for aeration of water. [1+2+5]

7. a) Differentiate between continuous and intermittent supply system. Explain layout of distribution system which is adopted in town or cities which have developed haphazardly without proper planning? [2+6]

   b)

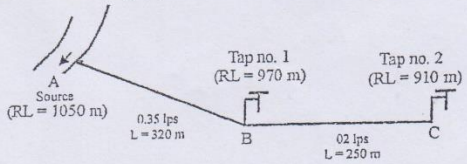

Design pipelines AB and BC for the following pipe network. A minimum pressure of 1 kg/cm^2 is required at the tap. Take Hazen William constant as 100 which pipe class have to be designed. Is there any option to reduce high level pipe class and how? [8]

8. Describe briefly the process of pipe lying in a water supply system. [4]

9. How do you define protection and maintenance of a water supply system? Discuss different types of maintenance work with examples. [1+3]

***

TRIBHUVAN UNIVERSITY
INSTITUTE OF ENGINEERING
Examination Control Division
2076 Ashwin

Exam.	Back		
Level	BE	Full Marks	80
Programme	BCE	Pass Marks	32
Year / Part	III / I	Time	3 hrs.

Subject: - Water Supply Engineering *(CE 605)*

- ✓ Candidates are required to give their answers in their own words as far as practicable.
- ✓ *Attempt All questions.*
- ✓ *The figures in the margin indicate Full Marks.*
- ✓ *Assume suitable data if necessary.*

1. What are the major components of water supply system? Discuss briefly with neat sketch. [4]
2. Describe and illustrate the possible water supply scheme components used in rural and urban area in Nepal. [4]
3. Data obtained from a baseline survey of a newly formed municipality in year 2016 A.D. are as follows. Population = 45,000, No. of day scholar students in school = 9500, No. of big animals = 8000, No. of small animals = 15000. There are twenty offices, two hospital with total 50 beds. Calculate the water demand of that municipality in design year with base period of 2 years and design period of 20 years. Assume the population growth rate of the community is 1.5% per annum and fire fighting as per National Board of fire under writers. [8]
4. How do you determine dissolved oxygen of water sample in lab using titrimetric method? Also, briefly illustrate about MPN. [4+4]
5. Sketch and explain the general river intake arrangement. What are the points to be considered for the selection of intake site? [8]
6. a) In a sedimentation tank (dimensions: 6m wide, 18m long and 3m depth), 4 million litres of water passes per day. Calculate a) detention period and b) surface overflow rate. Check the values with standard range. [8]

   b) Design a rapid sand filter for the population of 45,000 in the year 2021. Water demand is 110 lpcd, annual population growth rate is 2.1%. [8]

   c) Differentiate between super chlorination and break point chlorination. What is the significance of residual chlorine? Calculate the daily quantity of bleaching powder required in a treatment plant of capacity 20 million liters per day. Consider chlorine dose of 0.5mg/l assuming 35% chlorine available in bleaching powder. [8]
7. a)

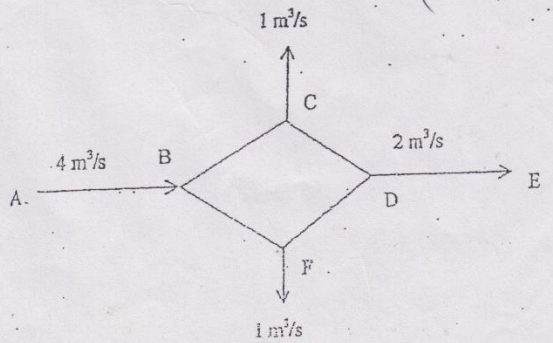

Determine velocity, head loss and discharge in the pipes BC, CD, BF and FD. If the diameter of pipes BC, CD, BF and FD are 1200 mm, 800 mm, 1000 mm, and 1000 mm respectively. Assume length of pipes are 100 m and coefficient of friction, f=0.03. (Hardy Cross) [8]

b) A rural area has designed year demand of water 22000 liters per day. The demand is met by a continuous system of supply from a river source with measured safe yield of 0.25 lps. The consumption pattern is as follows: [8]

Time (Hour)	5-7	7-12	12-17	17-19	19-5
Consumption (%)	25	35	20	20	0

8. Write down the requirements of good pipe material. Describe briefly polyethylene (PE), Polyvinyl chloride (PVC), and Polypropylene random copolymer (PPR) pipes. [4]

9. Write short notes on: *(Any Two)* [2×2]
   a) Aeration
   b) Service Reservoir and Clear water reservoir
   c) Fecal oral transmission route

***

TRIBHUVAN UNIVERSITY
INSTITUTE OF ENGINEERING
Examination Control Division
2075 Chaitra

Exam.	Regular / Back		
Level	BE	Full Marks	80
Programme	BCE	Pass Marks	32
Year / Part	III / I	Time	3 hrs.

Subject: - Water Supply Engineering *(CE 605)*

- ✓ Candidates are required to give their answers in their own words as far as practicable.
- ✓ *Attempt **All** questions.*
- ✓ *The figures in the margin indicate **Full Marks**.*
- ✓ *Assume suitable data if necessary.*

1. Discuss with sketch the main components to be provided in the public water supply scheme for a hilly area of Nepal. [4]
2. Extraction of excessive ground water is leading towards lowering ground water table in Kathmandu. List out the possible actions for its sustainable solution. [4]
3. What is meant by design period, base period and peak hour demand? Describe the various types of water demand and discuss the factors which affect the rate of demand in water supply scheme. [8]
4. Discuss the types of impurities present in water. Describe about the fecal-oral transmission route with a neat schematic diagram. [4+4]
5. Define intake. what are the components of intake? Sketch and explain general river intake arrangement. [8]
6. a) A water treatment plant has to purify water for a town with daily peak demand of 9 million liters. Design a rectangular sedimentation tank assuming the velocity of flow as 20cm/min and detention period of 4 hours. [8]

   b) A town with population of 35,000 in the year 2019 AD has a water supply rate of 200 lpcd. Determine the number and dimensions of the slow sand filter for the design year 2039. Assume that annual population growth rate of the town as 4.2%. Sketch with showing each components. [6+2]

   c) State different aspects of chorination for disinfecting water. Briefly describe the affecting factors in disinfection process. [4+4]
7. a) Water is to be supplied to a municipality in Nepal with forecasted population of 150,000 with 110 litres per capita per day. The variation in water demand is mentioned below. Calculate the capacity of service reservoir considering pumping at 6-9am and 6-9pm respectively. Neglect the fire demand and use analytical method. [8]

Time	6am – 9am	9am – 12 noon	12 noon – 3pm	3pm – 6pm	6pm - 9pm	9pm – 6am
% Demand	30	10	10	20	25	5

   b) What are the general considerations to be observed in the planning of distribution system? Under what condition would you recommend the use of intermittent system of water supply? What are its drawbacks? [8]
8. Enlist three materials commonly used for water supply pipe. Also describe their merits and demerits. [4]
9. What are the purpose of values in pipelines? Describe the working and function of cutoff valve with neat sketch. [4]

***

02 TRIBHUVAN UNIVERSITY
INSTITUTE OF ENGINEERING
Examination Control Division
2074 Chaitra

Exam.	Regular		
Level	BE	Full Marks	80
Programme	BCE	Pass Marks	32
Year / Part	III / I	Time	3 hrs.

Subject: - Water Supply Engineering *(CE605)*

- ✓ Candidates are required to give their answers in their own words as far as practicable.
- ✓ *Attempt **All** questions.*
- ✓ *The figures in the margin indicate **Full Marks**.*
- ✓ *Assume suitable data if necessary.*

1. What are the objectives of water supply? Enlist the requirements of wholesome water. [2+2]
2. Among the available sources, which type of source is preferred in the public water supply system in a community for the hilly region of Nepal and why? [4]
3. Data obtained from a baseline survey of a newly formed rural municipality in year 2018 A.D. are as follows. Population = 15,000, No. of day students in school = 1500, No. of big animals = 6500, No. of small animals = 8000. There are altogether 10 offices, one hospital with total 25 beds, No. of tea shops = 12, No. of health post = 2 and number of police check post = 2 Neglect fire fighting demand. Calculate the water demand of that rural municipality in design year with base period of 2 years and design period of 20 years. Assume the population growth rate of that community is 1.8 % per annum. [8]
4. What is an indicator organism? How can you determine E-coli from the membrane filter technique in laboratory? [1+3]
5. Describe spring intake constructed in a rural area with a neat sketch showing plan, elevation, section and protection work. [8]
6. What do you mean by coagulant? What are the affecting factors in coagulation? Briefly describe. [8]
7. Describe the construction of Rapid Sand Filter with neat sketch and its designed considerations. Briefly describe its operation and maintenance showing components in sketch. [8]
8.

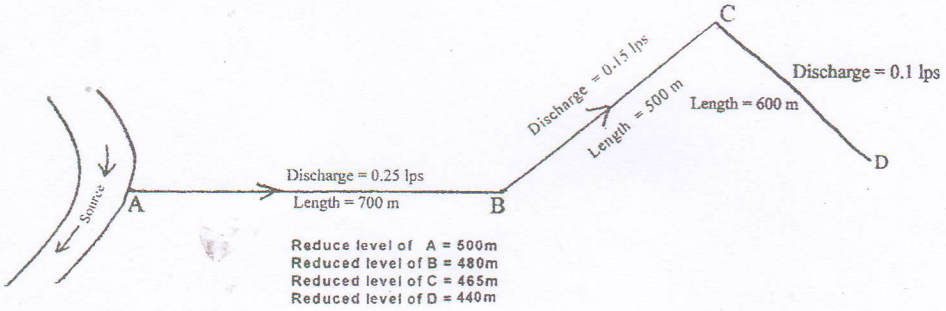

A layout of water distribution is as shown below. Design pipelines AB, BC and CD considering Hazen-Willium's constant of 120. Minimum pressure required at B, C and D is 12m of water. [8]

9. Define break point chlorination. Describe in details about how pH and temperature affect the relative distribution of hypocholorous (HOCl) and hypochorite ions (OCl^-) in unit process of chlorination. [2+6]

10. A rural area has a design year demand of water 20,000 litrers per day. The demand is met by an intermittent system of supply two times a day at 7-10 and 17-20 (altogether 6 hrs) [8]

Time (Hour)	5-7	7-12	12-17	17-20	20-5
Consumption (%)	20	35	10	25	10

Determine the balancing reservoir capacity for that rural area.

11. Describe briefly on the layout of distribution system with their pros and cons. Also recommend improvements over traditional layout system. [6+2]

12. Describe reflux valve and air relief valve with necessary sketches. [2+2]

***

02 TRIBHUVAN UNIVERSITY
INSTITUTE OF ENGINEERING
Examination Control Division
2073 Shrawan

Exam.	New Back (2066 & Later Batch)		
Level	BE	Full Marks	80
Programme	BCE	Pass Marks	32
Year / Part	III / I	Time	3 hrs.

Subject: - Water Supply Engineering *(CE605)*

- ✓ Candidates are required to give their answers in their own words as far as practicable.
- ✓ *Attempt **All** questions.*
- ✓ *The figures in the margin indicate **Full Marks**.*
- ✓ *Assume suitable data if necessary.*

1. Draw typical layout of water supply schemes for rural and urban areas. Describe briefly the function of each component. [4]
2. Differentiate between shallow and deep wells with neat sketch and their characteristics with respect to water quality and quantity. [4]
3. Data obtained from a baseline survey of a newly formed municipality in year 2016 A.D are as follows. No. of day students in school = 2500, No. of big animals = 4000, No. of small animals = 6400. There are twenty offices, one hospital with 50 beds. The total water demand of municipality in design year with base period of 2 years and design period of 20 years is 800 m^3. The population growth rate of that community is 1.9% per annum. Determine the population in survey year. [8]
4. a) Describe in detail about the multiple tube fermentation technique for the determination of E-coli in lab. [4]

   b) Determine total alkalinity and concentration of calcium and magnesium in the water sample if both calcium and magnesium ions were found equal. Total hardness is 280 mg/l and carbonate hardness is 75 mg/l. [4]
5. Sketch and explain the general river intake arrangement. What are the points to be considered for the selection of site for intake? [8]
6. a) Describe, with the help of a neat sketch, a rapid sand filter. Explain its working and cleaning. [8]

   b) Design a rectangular sedimentation tank for water treatment in a city with population of 20000. Considering the settling velocity of particles 0.4 mm/sec, Length = 2xWidth and detention period of 2 hours. [8]

   c) Design a water softener for a flow 20,000 l/hr, hardness = 450 mg/l as $caco_3$, allowable hardness after treatment = 50 mg/l as $caco_3$ ion exchange capacity of the resin = 20 kg /m^3 of the resin, regeneration period = 7.5 hours. [8]
7. a) Describe briefly on the layout of distribution system with their pros and cons. Also recommen improvements over transitional layout system. [8]

   b) The water demand of a city is 10,000 m^3/day. The water demand is to meet from the river flowing under gravity to the reservoir. The water is supplied to the consumers from the reservoir by continuous system. Calculate the capacity of service reservoir for the consumption pattern as shown in figure below. [8]

Time	05-07	07-12	12-17	17-19	19-05
Water consumption (%)	25	30	15	20	10

   Find the water level in the reservoir at 6, 12, 18 and 24 hours.
8. Enlist three materials commonly used for water supply pipe. Also describe their merits and demerits. [4]

02 TRIBHUVAN UNIVERSITY
INSTITUTE OF ENGINEERING
Examination Control Division
2072 Chaitra

Exam.	Regular		
Level	BE	Full Marks	80
Programme	BCE	Pass Marks	32
Year / Part	III / I	Time	3 hrs.

Subject: - Water Supply Engineering *(CE605)*

- ✓ Candidates are required to give their answers in their own words as far as practicable.
- ✓ *Attempt **All** questions.*
- ✓ *The figures in the margin indicate **Full Marks**.*
- ✓ *Assume suitable data if necessary.*

1. What do you understand by water supply system? Describe its historical development. [4]
2. Determine the storage capacity of impounded reservoir for a city with a water demand of $4\times10^6 m^3$ per month. The run off discharge in river is given as in table: [4]

Month	April	May	June	July	Aug.	Sep.	Oct.	Nov.	Dec.	Jan.	Feb.	March
Inflow ($10^6 m^3$)	5.1	5.9	8.3	8.9	7.5	5.0	3.5	3.0	2.0	1.6	2	2.4

3. Briefly describe the factors affecting water demand and variation of hourly water demand. [8]
4. a) Describe about the fecal-oral transmission route with neat schematic diagram. [4]
   b) The total hardness of water is 150 mg/*l* and carbonate hardness is 60 mg/*l*. All the three bi-valent metallic ions causing hardness are same. Determine the non-carbonate hardness, alkalinity and concentration of bi-valent metallic ions. [4]
5. With neat sketches describe the factors that should be considered while constructing the spring intake. [8]
6. a) Explain briefly the theory of settlement of discrete particles through quiescent liquids. How do you modify the theory to consider the temperature affect? [8]
   b) The population of a city is 50,000. Design a rapid sand filter including design of filter media, base material and underdrainage system. [8]
   c) What dose will be necessary pH = 8 if 0.5 mg/*l* of total chlorine is required for disinfection of water at pH = 7.0. Find the contact time required at pH = 8.0, if it is given that initially 10 minutes contact time is required at pH = 7.0. Take n = 1.5 in the equation $c^n t$ = constant, Ki = 2.7×10^{-8} mol/lit. [8]
7. a) Describe a purpose and construction of service reservoirs with neat sketches. [8]
   b)

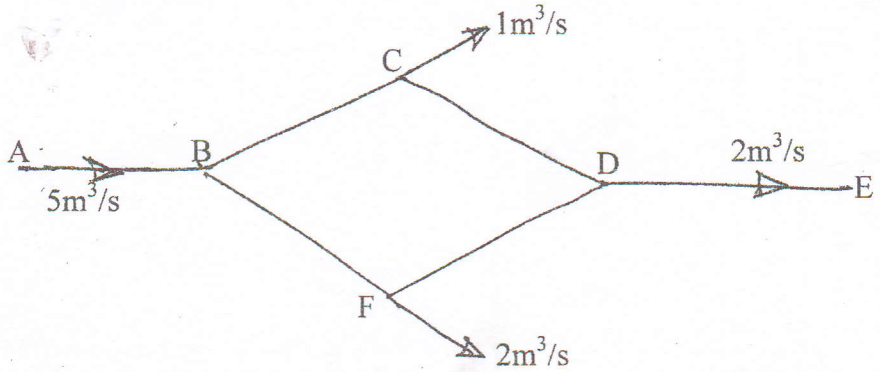

Determine the velocity, head loss and discharge in the pipes BC, CD, BF and FD

   The length of pipe BC, CD, BF and FD are 100 m, 200 m, 300 m and 100 m respectively and dia of all pipes are 0.1m and Darcy's coefficient of friction, f = 0.03. [8]

8. Describe briefly the process of pipe laying and joining. [4]
9. Why break pressure tank is necessary in a water supply scheme? Discuss its construction

02 TRIBHUVAN UNIVERSITY
INSTITUTE OF ENGINEERING
Examination Control Division
2072 Kartik

Exam.	New Back (2066 & Later Batch)		
Level	BE	Full Marks	80
Programme	BCE	Pass Marks	32
Year / Part	III / I	Time	3 hrs.

Subject: - Water Supply Engineering *(CE605)*

- ✓ Candidates are required to give their answers in their own words as far as practicable.
- ✓ *Attempt **All** questions.*
- ✓ *The figures in the margin indicate **Full Marks**.*
- ✓ *Assume suitable data if necessary.*

1. Discuss about the importance of water. Enlist the objectives and necessity of water supply schemes. [4]
2. Discuss the selection criteria to choose a source of water supply. [4]
3. Determine the population of the town in the year 2088 by (a) Arithmetical increase method (b) Geometrical increase method and (c) Decreased rate of growth method. The census population of the city is as follows: [8]

Year	2068	2058	2048	2038	2028
Population	65,500	57,000	47,000	37,000	29,000

Calculate the design year and total water demand for a Nepalese town assuming the per capita demand of 120 lpcd.

4. Define indicator organisms. Describe the procedure of determining coliform in laboratory by MPN method. [8]
5. What are the components of intake? Enlist and discuss the factors governing the site selection for intake. [8]
6. a) In a continuous flow settling tank 30 m long and 3 m deep, what detention time would you recommend for effective removal of 0.03 mm particles at 25°C. Assume specific gravity of particles = 2.65. Also determine the percentage of 0.025 mm particles removed in the same tank at 20°C. [8]

   b) Describe the effects of hardness. Explain zeolite water softener with advantage and disadvantages. [8]

   c) Mention the common methods of disinfection. Calculate the daily quantity of alum and bleaching powder required in a treatment plant of capacity 25 million liters per day. Consider optimum does of alum as 15 mg/l and chlorine does of 0.5 mg/l assuming 30% chlorine available in bleaching power. [8]
7. a) Describe the design steps for designing water supply distribution system with mentioning design criteria. [8]

   b) A village has design year demand of water 20000 liters per day. The demand is met by a continuous system of supply from a spring source with measured yield of 0.25 lps. The consumption pattern is as follows. [8]

Time (Hours)	5-7	7-12	12-17	17-19	19-5
Consumption (%)	25	35	20	20	0

Is balancing storage tank necessary? Calculate its capacity if necessary. Justify your answer.

8. What are the requirements of good pipe material? [4]
9. What is the function of air valve? Describe its working with a neat sketch. [4]

***

02 TRIBHUVAN UNIVERSITY
INSTITUTE OF ENGINEERING
Examination Control Division
2071 Shawan

Exam.	New Back (2066 & Later Batch)		
Level	BE	Full Marks	80
Programme	BCE	Pass Marks	32
Year / Part	III / I	Time	3 hrs.

Subject: - Water Supply Engineering *(CE605)*

- ✓ Candidates are required to give their answers in their own words as far as practicable.
- ✓ *Attempt **All** questions.*
- ✓ *The figures in the margin indicate **Full Marks**.*
- ✓ *Assume suitable data if necessary.*

1. Differentiate potable and wholesome water, polluted and contaminated water. Write down the requirements of wholesome water in brief. [4]

2. Why ground water source is generally chosen for supplying drinking water scheme? What are the common ground water quality parameters? Discuss them with reference to health and treatment. [4]

3. Safe yield of a proposed spring is 5 liter per second and per capita water demand is 65 lpcd. Calculate the current population that can be taken under the scheme if design period is 20 years and population growth rate is 1.7% per annum. [8]

4. The hardness of a water sample was found to be 300 ml/l as $CaCO_3$. The hardness was found due to Ca and Mg ions only. The concentrations of these ions are equal in water. The water analysis showed the concentrations of HCO_3, was 150 mg/l. Calculate (i) the concentrations of Ca and Mg (ii) alkalinity of water and (iii) carbonate hardness and non-carbonate hardness of water. [8]

5. Generally, which type of intake is used in hilly area of Nepal? Why? Describe such intake with a neat sketch showing plan, elevation, section and protection work. [8]

6. a) A rectangular sedimentation tank is to treat 10 MLD of water. A detention basin of width to length ratio of 1/3 is proposed to trap all particles larger than 0.04 mm is size. Assuming a specific gravity of particles at 20°C is 2.65. Compute the tank dimensions. If the depth of the tank is 3.5 m, calculate the detention time. [8]

   b) Determine amount of bleaching powder required annually in a water treatment plant treating 10MLD of water if 0.3 ppm of chlorine dose is required. Available bleaching powder contains 27% of chlorine. Describe the break point chlorination in water treatment process. [8]

   c) Write down the purpose of aeration. Describe methods of aeration with sketch. [8]

7. a)

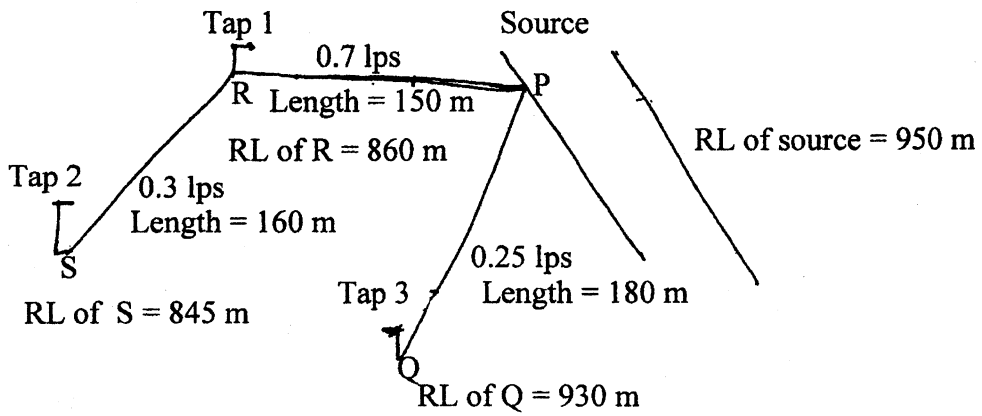

Design pipes PQ, PR and RS. Minimum pressures have to be maintained at 1 kg/cm^2 in all taps. Take Hazen William constant C = 110 [10]

   b) Briefly describe the layout of distribution system. [6]

8. Write down the requirements of good pipe material. Describe briefly concrete pipe, C.I pipe and PPR pipe. [4]

9. Enlist the requirements of the public stand post along with its importance in rural areas. [4]

***

02 TRIBHUVAN UNIVERSITY
INSTITUTE OF ENGINEERING
Examination Control Division
2071 Chaitra

Exam.	Regular		
Level	BE	Full Marks	80
Programme	BCE	Pass Marks	32
Year / Part	III / I	Time	3 hrs.

Subject: - Water Supply Engineering *(CE605)*

- ✓ Candidates are required to give their answers in their own words as far as practicable.
- ✓ *Attempt **All** questions.*
- ✓ *The figures in the margin indicate **Full Marks**.*
- ✓ *Assume suitable data if necessary.*

1. Draw a schematic diagram for rural and urban water supply scheme. Describe the functions of each component. [4]
2. Differentiate between shallow and deep wells. Discuss their suitability with respect to water quantity and quality. [4]
3. Calculate the design discharge for design year 2030 for a village in Surkhet District. The data collected in survey year 2015 is as below: [8]

   Survey year population = 1500
   Population growth rate = 2.0% per year
   Number of buffalos = 345
   Number of cows = 450
   Number of goats = 800
   Number of chickens = 2000
   Number of boarder students = 64
   Number of day scholar students = 450
   Number of offices = 3

4. a) Describe the types of water washed diseases and its preventive measures. [4]

   b) The analysis of water showed the following results in mg/l: [4]

   Ca = 65; Mg = 35; Na = 101.5; K = 21.5; HCO_3 = 248; SO_4 = 221.8

   Find the total hardness, carbonate hardness and non-carbonate hardness.

5. Which type of intake do you recommend in rural hilly area? Describe its construction with neat sketch. [8]
6. a) Determine the size of rectangular sedimentation tank having its length as twice of its width to settle the particles with settling velocity of 0.2 mm/sec with a settling period of 3 hours to treat water for population of 20000 with a peak allowance of 112 lpcd. [8]

   b) What do you mean by aeration of water? Why it is required? Describe the various methods of aeration. [8]

   c) Explain break point chlorination. Calculate the required quantity of commercial bleaching powder for the disinfection of water in rural water supply schemes: [8]

   i) Chlorine content in the commercial bleaching powder = 35%
   ii) Dose of chlorine = 2.00 mg/l
   iii) Water demand per day = 500000 liters

02 TRIBHUVAN UNIVERSITY
INSTITUTE OF ENGINEERING
Examination Control Division
2070 Chaitra

Exam.	Regular		
Level	BE	Full Marks	80
Programme	BCE	Pass Marks	32
Year / Part	III / I	Time	3 hrs.

Subject: - Water Supply Engineering *(CE605)*

- ✓ Candidates are required to give their answers in their own words as far as practicable.
- ✓ *Attempt **All** questions.*
- ✓ *The figures in the margin indicate **Full Marks**.*
- ✓ *Assume suitable data if necessary.*

1. Draw a schematic diagram of a typical urban and rural water supply system and briefly describe the function of each component. [4]

2. For the water supply of a town with the daily requirement of 0.25 MLD, it is proposed to construct a distribution reservoir. The consumption pattern is as follows: [4]

7 AM to 8 AM	30% of days supply
8 AM to 5 PM	35% of days supply
5 PM to 6:30 PM	30% of days supply
6:30 PM to 7 AM	5% of days supply

The pumping is to be done at a constant rate of 0.032 l/hr for 8 hrs (8AM to 4PM). Determine the required capacity of balancing reservoir by analytical method.

3. Data obtained from a baseline survey of a village in year 2070 B.S. are as follows. Population of village = 2700, No. of day scholar students = 220, No. of big animals = 240, No. of small animals = 460. There are two offices, one health post. Calculate the water demand of that village in design year with base period of 5 years and design period of 20 years. Assume the population growth rate of that village as 1.89% per annum. [8]

4. What are E-coli? Are they harmful to human beings? Why is their presence tested in water for drinking purpose. Describe the membrane filtration technique method. [8]

5. What are the factors that should be considered during selection of an intake site? Describe the characteristics of wet reservoir intake with neat sketch. [8]

6. a) Differentiate between super chlorination and break-point chlorination. Explain break-point chlorination with a neat sketch explaining the types of chlorine form available in the various stages of the break-point curve. What is the significance of residual chlorine? [8]
   b) An old tank having dimension of 11m×5m×3m is available in a village. It is proposed to use as a settling tank. At least 93 percent of particles having diameter of 0.025mm, specific gravity 2.65 is expected to remove on the tank at 20°C. What will be an overflow rate on using that tank? Does the tank dimension is enough to remove 99 percentages of particles having diameter 0.05 mm at same conditions? [8]
   c) Differentiate between slow sand filter and rapid sand filter. [8]

7. a) State the factors you would take into consideration and the procedure you would follow in designing a distribution system for the water supply of a city. [8]
   b)

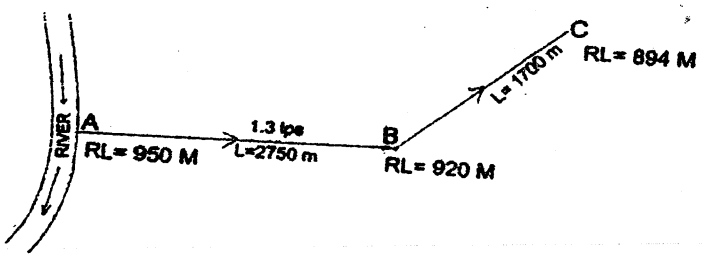

A layout of water distribution is shown in figure below. Design pipelines AB and BC considering Hazen-William's Coefficient = 100. Minimum pressure required at B and C is 10m of water. [8]

8. Describe in detail the process of pipe laying of a water supply system. [4]
9. Why break pressure tank is necessary in a water supply scheme? Describe its construction with neat sketches. [4]

***

04 TRIBHUVAN UNIVERSITY
INSTITUTE OF ENGINEERING
Examination Control Division
2070 Chaitra

Exam.	Old Back (2065 & Earlier Batch)		
Level	BE	Full Marks	80
Programme	BCE	Pass Marks	32
Year / Part	III / I	Time	3 hrs.

Subject: - Water Supply Engineering *(EG628CE)*

- ✓ Candidates are required to give their answers in their own words as far as practicable.
- ✓ *Attempt any Five questions.*
- ✓ *All questions carry equal marks.*
- ✓ *Assume suitable data if necessary.*

1. a) Discuss briefly about the faecal oral transmission route. Draw the schematic flow diagram of water supply system in rural and urban sectors and briefly describe major function of each component.

   b) A newly established town with a population of 1.3 million is to be supplied with water daily at 110 liters per head. The variation in demand is as follows.

Time	Consumption %
05.00-10.00	55
10.00-14.00	10
14.00-18.00	20
18.00-22.00	10
22.00-05.00	5

   Determine analytically the balancing reservoir capacity assuming pumping to be done at a uniform rate and the period of pumping is 5 A.M to 6 P.M. Neglect fire demand.

2. a) What are indicator organisms? Describe in detail about the membrane filter technique for the determination of E-coil in laboratory.

   b) Determine the settling velocity of a discrete particle having the diameter 0.17 mm; specific gravity 2.65 in water. The temperature of fluid is 21°C.

3. a) Explain theory of sedimentation with coagulation in water supply system. What are the factors affecting chlorination?

   b) Determine the population of a rural area for the year 2055AD (any four methods). Compute the expected daily water quantity requirement for one proposed population with justification.

Year	1971	1981	1991	2001	2011
Population	32000	36000	44000	52000	57000

4. a) Describe the various water borne diseases that are transmitted through polluted water and their preventive strategies.

   b) Average water consumption rate is 45 lps in the village. Design a slow sand filtration unit for a community having the population of 3500 at the base year 2048AD. Assume necessary data suitably.

5. a) What is the purpose of aeration? Discuss various aeration methods commonly used in water treatment.

   b)

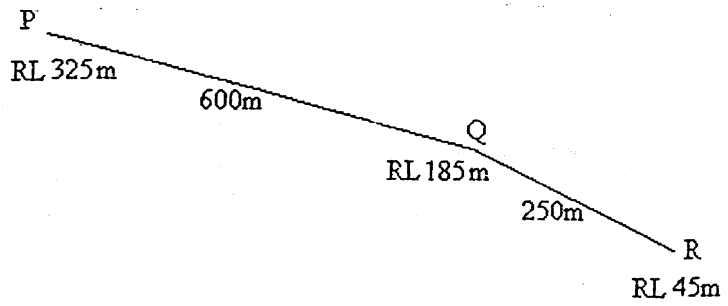

Design suitable diameter of continuous main transmission pipe lines PQ and QR shown below. The average water requirement is 60 lpcd. The storage tank is fixed at point P of R.L. 325.0m. The water is distributed only after the point Q for a population of 2500 and R for a population of 21000. If the minimum pressure head of water is to be 15.0m at Q and R. Assume Hazen Williams' coefficient C as 100 and other necessary requirements if necessary.

6. Write short notes on: (any four)

   a) GI and CI pipe
   b) Jar test
   c) Public stand post
   d) Spigot and socket joint
   e) Globe valve

***

02 TRIBHUVAN UNIVERSITY
INSTITUTE OF ENGINEERING
Examination Control Division
2069 Chaitra

Exam.	Regular		
Level	BE	Full Marks	80
Programme	BCE	Pass Marks	32
Year / Part	III / I	Time	3 hrs.

Subject: - Water Supply Engineering *(CE605)*

- ✓ Candidates are required to give their answers in their own words as far as practicable.
- ✓ *Attempt **All** questions.*
- ✓ *The figures in the margin indicate **Full Marks**.*
- ✓ *Assume suitable data if necessary.*

1. Enlist objectives of water supply system focusing for rural water supply in Nepal. Draw its schematic diagram mentioning components. [4]

2. The city has an average water demand of 6202 million liters per month. Calculate the capacity of impounded reservoir. The flow in the river is shown below. [4]

Month	Inflow (m^3/s)	Month	Inflow (m^3/s)	Month	Inflow (m^3/s)
January	2.97	May	0.51	September	4.00
February	1.99	June	1.00	October	5.00
March	1.00	July	2.00	November	4.00
April	0.00	August	3.00	December	2.80

3. The survey data collected for a water supply scheme in a village of Nepal is given below: [8]
   Survey year = 2013
   Base period = 3 years
   Design period = 15 years
   Population = 250
   No. of cows = 200
   No. of goats = 500
   No. of chickens = 5000
   Annual population growth rate = 1.5%
   No. of day scholars in school = 100
   No. of boarders in school = 10
   No. of health post = 1
   No. of tea shop = 1
   VDC office = 1
   Calculate total water demand for design year.

4. a) Describe fecal-oral transmission route of disease with a neat schematic diagram. [4]
   b) If 400ml of water with a pH of 6 is mixed with 700ml of water with a pH of 8, what will be the resultant pH of the mixture? [4]

5. What are the factors that should be considered during selection of an intake site? With neat sketches, describe the construction of a spring intake. [8]

6. a) Find the settling velocity of silica particle of size 0.02cm with specific gravity 2.65 in water at 20°C? Take kinematic viscosity of water at 20°C as 1.007 centistokes. [8]
   b) Design rapid sand filter for a population of 60000 nos for a newly growing urban area. [8]
   c) What is break point chlorination? How can you obtain the break point? Describe. How much quantity of bleaching power is to be added in the treatment plant to disinfect 2 MLD of water, if the does of chlorine is 0.5 ppm? [8]

7. a) Briefly describe the layout of distribution system with their advantages and disadvantages. How can you improve the traditional layout system for betterment? [6+2]

b)

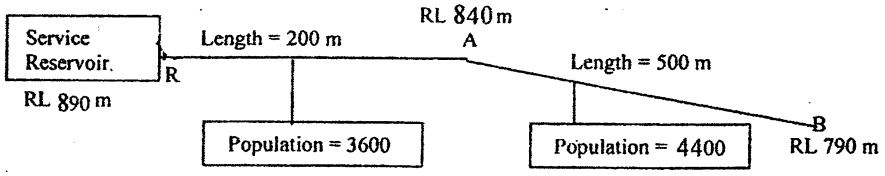

Design pipes RA and AB for the water distribution network shown below: [8]

Take per capita demand of water as 200 lpcd. Assume peak factor = 3 and Hazen Williams Constant C = 100. The residual pressure at any point in the distribution system should not be less than 15m. Check velocity in the pipes also.

8. Describe briefly the process of pipe laying and jointing. [4]

9. Why pressure relief valves are necessary? Describe with a neat sketch. [1+3]

***

02A TRIBHUVAN UNIVERSITY
INSTITUTE OF ENGINEERING
Examination Control Division
2069 Ashad

Exam.	New Back (2066 & Later Batch)		
Level	BE	Full Marks	80
Programme	BCE	Pass Marks	32
Year / Part	III / I	Time	3 hrs.

Subject: - Water Supply Engineering *(CE 605)*

- ✓ Candidates are required to give their answers in their own words as far as practicable.
- ✓ *Attempt **All** questions.*
- ✓ *The figures in the margin indicate **Full Marks**.*
- ✓ *Assume suitable data if necessary.*

1. Describe briefly about objectives of water supply and its necessary components for water supply system. [4]
2. Describe various sources of surface water with respect to their quantity and quality. [4]
3. Draw a schematic diagram of a typical water supply system and list its components. Determine the population of the town in year 2021 and 2026 by (i) Arithmetical increase method and (ii) Decreased rate of growth method from the following details: [8]

Year A.D.	1961	1971	1981	1991	2001	2011
Population	18000	27000	38000	51000	66000	83000

4. What are indicator organism? Describe in detail about the membrane tube fermentation technique for the determination of E-coil in laboratory. [8]
5. What is an intake? Describe spring intake with neat sketches. [8]
6. a) Find the quantity of alum and chlorine required in a treatment plant of capacity 12 million lit/day. If optimum dose of alum is 3 mg/*l* and residual chlorine is expected in the distribution pipe is at the concentration of 0.2mg/*l*. [8]

   b) Find the settling velocity of silica particle of specific gravity 2.65 at 10°C if the diameter of the particle is 0.05cm. Assume kinematic viscocity at 10°C is 0.91 centistokes. [8]

   c) Design a rectangular shape plane sedimentation tank to treat 3.75 *l*/s of water. Assume effective depth as 2.1m and detention time as 4 hours. [8]
7. a) Compare the continuous and intermittent system of water supply. [6]

   b)

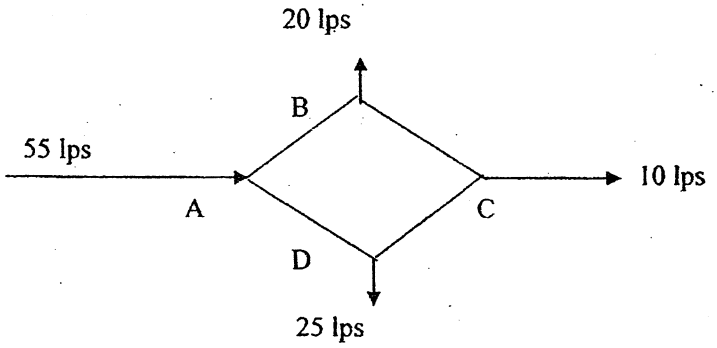

Calculate the discharge in pipes AB, BC, AD and CD for the water distribution network giving below by using Hardy-cross method. The available data of network are as follows: [10]

Pipe	Length (in meter)	Diameter (in mm)
AB	400	300
BC	300	200
AD	500	400
CD	500	300

Hazen Williams coefficient as 100 for all pipes. Assume other necessary data suitably.

8. Describe briefly the flanged joint and reflux valve with neat sketches. [4]
9. Describe the construction of break pressure tank with neat sketches. [4]

***

02 TRIBHUVAN UNIVERSITY
INSTITUTE OF ENGINEERING
Examination Control Division
2068 Chaitra

Exam.	Regular		
Level	BE	Full Marks	80
Programme	BCE	Pass Marks	32
Year / Part	III / I	Time	3 hrs.

Subject: - Water Supply Engineering *(CE 605)*

- ✓ Candidates are required to give their answers in their own words as far as practicable.
- ✓ *Attempt **All** questions.*
- ✓ *The figures in the margin indicate **Full Marks**.*
- ✓ *Assume suitable data if necessary.*

1. Draw a schematic diagram of a typical water supply system and list its components. [4]
2. What are indicator organism? Describe in detail about the membrane tube fermentation technique for the determination of E-coli in laboratory. [8]
3. a) An old tank having dimension of 12m × 5m × 3m is available in a village. It is proposed to use as a settling tank. At least 95 percentage of particles having diameter of 0.025mm, specific gravity 2.65 is expected to remove on that tank at 20°C. What will be an overflow rate on using that tank? Does tank dimension is enough to remove 99 percentage of particles having diameter 0.04mm at same conditions? [10]

   b) Suppose you are a team member of a pre-feasibility study for a rural water supply project. How do you convince the community during disputes regarding the ownership of water sources and priorities of using water sources? [4]
4. a) Enlist the requirements of the public stand post along with its importance in rural areas. [4]

   b) Explain break point chlorination in relation to water supply system. Explain significance of residual disinfectant. [6]
5. a)

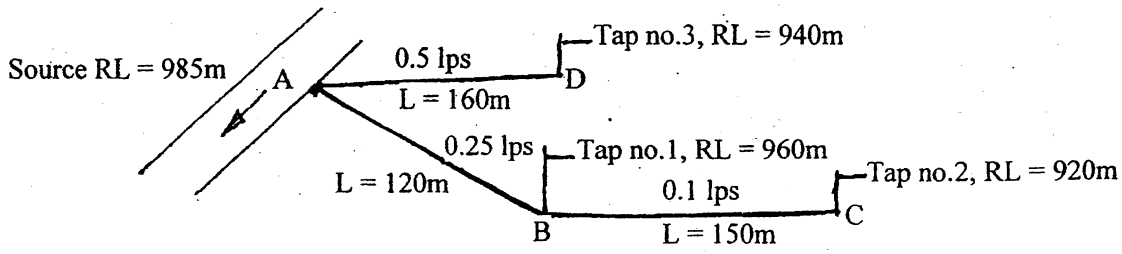

Design pipelines AB, BC and AD for the following pipe network. A minimum pressure of 1 kg/cm^2 is required at the tap. Take Hazen william constant C = 100. [8]

   b) Describe, with their respective merit and demerit, of various methods of distribution of water. [8]
6. When reservoir intake is constructed? Describe a typical reservoir intake. [8]

   OR

   Describe a dry type river intake with a neat sketch.
7. With neat sketches describe the construction of rapid sand filter. [8]

OR

What are the purpose of aeration? Describe the various methods of aeration.

8. Why pipe joints are required? Describe socket and spigot joint with a neat sketch. [4]

9. Determine the population of the town in the year 2021 and 2026 by (i) Arithmetical increase method (ii) Geometrical increase method and (iii) Decreased rate of growth method. [8]

Year A.D	1961	1971	1981	1991	2001	2011
Population	18000	27000	38000	51000	66000	83000

***

05 TRIBHUVAN UNIVERSITY
INSTITUTE OF ENGINEERING
Examination Control Division
2068 Baishakh

Exam.	**Regular / Back**		
Level	BE	**Full Marks**	80
Programme	BCE	**Pass Marks**	32
Year / Part	III / I	**Time**	3 hrs.

Subject: - Water Supply Engineering

- ✓ Candidates are required to give their answers in their own words as far as practicable.
- ✓ *Attempt any **Five** questions.*
- ✓ *The figures in the margin indicate **Full Marks**.*
- ✓ *Assume suitable data if necessary.*

1. a) Draw typical flow diagrams of rural and urban water supply schemes showing the essential components. Describe the function of each component. [4+4]

   b) The yield of water form a catchment area is given below. Determine analytically the minimum storage capacity of impounded reservoir to maintain a constant draft of 4.4 milling m^3 of water per month. Neglect all losses and wastage. [8]

Month	Jan	Feb	Mar	Apr	May	Jun	Jul	Aug	Sep	Oct	Nov	Dec
Inflow million m^3	1.5	2.0	2.5	5.0	6.0	8.2	9	7.5	5.0	3.5	3.1	2.0

2. a) Briefly describe about variation of demand and factors affecting the water demand. [8]

   b) Estimate the total water requirement for a rural area for the year 2025 AD by forecasting the population by incremental increase method with the following data. [8]

Year	1950	1960	1970	1980	1990	2000
Population	7150	7680	8425	9265	11780	14339

   There are 4 schools with 125 day scholar students and staffs in each school, livestock (3520 chicken/ducks and 170 big animals), 2 health posts with 5 beds capacity and other offices with 345 staffs altogether.

3. a) Describe different types of water borne diseases, their transmission mechanism and preventive measures in brief. [8]

   b) In a continuous flow settling tank 30m long and 3m deep, what velocity of water would you recommend for effective removal of 0.02mm particles. Express the velocity in mm/min. Assume specific gravity of particles = 2.65 and kinematic viscosity of water = 0.01 cm^2/sec. [8]

4. a) With neat sketches describe a spring intake. [8]

   b) Average water consumption rate is 150 lpcd in an urban area. Design a slow sand filtration unit for a community having the population of 10000 at the base year 2068. [8]

5. a) Describe the factors that should be considered while selecting pipe materials for water supply schemes. Give comparative merits and demerits of cast iron and steel pipes. [4+4]

b) A newly established town with a population of 1.2 million is to be supplied with water daily at 45 liters per capita. Water have to be stored also for fire demand keeping at least 1% of total demand. The variation in demand is as follows: [8]

Time	Consumption %
05.00 – 07.00	25
07.00 – 12.00	35
12.00 – 17.00	20
17.00 – 19.00	20
19.00 – 05.00	0

Determine analytically the balancing reservoir capacity assuming pumping to be done at on uniform rate and the period of pumping is 5.00 A.M. to 10.00 A.M. and 5.00 P.M. to 8.00 P.M. in two shifts.

6. Write short notes on: (any four) [4×4]

a) Public Standpost
b) Systems of Water Supply
c) Socket and Spigot Joint
d) Maintenance of Water Supply Scheme
e) Laying of Pipeline
f) Infiltration Gallery

***

05 TRIBHUVAN UNIVERSITY
INSTITUTE OF ENGINEERING
Examination Control Division
2067 Ashadh

Exam.	Regular/Back		
Level	BE	Full Marks	80
Programme	BCE	Pass Marks	32
Year / Part	III / I	Time	3 hrs.

59/80

Subject: - Water Supply Engineering

- ✓ Candidates are required to give their answers in their own words as far as practicable.
- ✓ *Attempt any **Five** questions.*
- ✓ *All questions carry equal marks.*
- ✓ *Assume suitable data if necessary.*

1. a) List out various sources of water used in water supply scheme. Explain surface sources of water with respect to suitability, water quality and quantity. (6)

   b) The yield of water from a catchment area during each successive month is given below: (6)

Month	Jan	Feb	Mar	Apr	May	Jun	Jul	Aug	Sep	Oct	Nov	Dec
Inflow million m^3	1.40	2.10	2.80	2.80	8.40	11.90	11.90	7.70	2.52	2.25	1.96	1.68

   Determine analytically the storage capacity required of impounded reservoir to maintain a constant draft of 4.78 million m^3 of water per month.

2. a) What do you understand by indicator organisms? Describe in brief about various water borne diseases, their transmission mechanism and preventive measures. (6)

   b) Estimate the population of a town for design year 2030 AD by any three methods and calculate the design quantity of water in litres/day. The census data are as follows: (5)

Year (AD)	1970	1980	1990	2000
Population	40000	45000	55000	62000

   Also consider fire demand and losses and wastage.

   Ramesh

3. a) What do you mean by aeration of water? Why is it required? Describe briefly about various methods used for aeration of water. (6)

   b) Design a rectangular sedimentation tank for a town to purify the water of at a rate of 8×10^6 litres per day. Assume velocity of flow as 15cm/minute and detention period as 5 hrs. (7)

4. a) What do you understand by sedimentation with coagulation? Why is it necessary? Explain the different processes involved in sedimentation with coagulation.

   b) If 0.7 mg/lit of total chlorine is required for satisfactory disinfection of water at pH = 7.0. What dosage will be necessary at pH = 8.0. If it is given that initially 12 minutes contact time is required at pH = 7.0. Find the contact time required at pH = 8.0, if n = 1.5 in the equation $c \times t$ = constant, take $k_i = 2.7 \times 10^{-8}$ mol/lit.

5. a) Define intake? Describe the construction of a spring intake generally used in hilly areas of Nepal. (6)

   b)

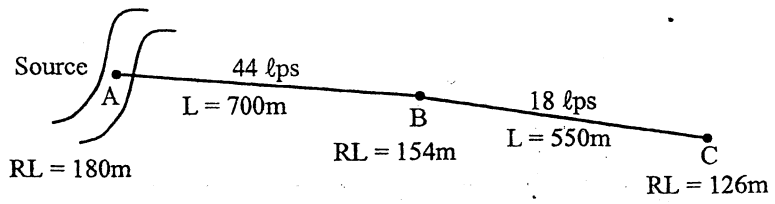

Design pipeline AB and BC in the pipe network as shown in figure. (7)

   Minimum pressure in pipe line should be 1.5 kg/cm^2. Take Hazen William's coefficient as 100.

6. Write short notes on: (any four) (10)
   - a) Removal of iron and manganese
   - b) Infiltration wells
   - c) Membrane filter technique
   - d) Break pressure tank
   - e) Negative and positive impacts of w/s scheme
   - f) Factors affecting water demand

.05 TRIBHUVAN UNIVERSITY
INSTITUTE OF ENGINEERING
Examination Control Division
2066 Jestha

Exam.		Back	
Level	BE	Full Marks	80
Programme	BCE	Pass Marks	32
Year / Part	III / I	Time	3 hrs.

Subject: - Water Supply Engineering

- ✓ Candidates are required to give their answers in their own words as far as practicable.
- ✓ *Attempt any **Five** questions.*
- ✓ ***All** questions carry equal marks.*
- ✓ *Assume suitable data if necessary.*

1. a) Describe the factors affecting the water demand. How a peak demand is calculated?

   b) The city has an average water demand of 9688 million liters per month. Calculate the capacity of impounded reservoir. The flow in the river is shown below.

Month	Inflow (m^3/s)	Month	Inflow (m^3/s)
January	2.51	July	1.30
February	2.11	August	3.00
March	1.20	September	4.00
April	0.00	October	5.2
May	0.11	November	4.00
June	1.00	December	1.80

2. a) Describe the membrane filtration technique for the determination of coliforms.

   b) Population of a town as obtained from the census report is as follows:

Year A.D.	1951	1961	1971	1981	1991	2001
Population	18000	27000	38000	51000	66000	83000

   Determine the population of the town in the year 2011 and 2016 by (i) Arithmetical increase method, (ii) Geometrical increase method and (iii) Decreased rate of growth method.

3. a) If there are two samples P and Q from the different treatment plants having the pH values of 6.5 and 7.8. Calculate how many times the sample is acidic than sample B.

   b) With neat sketch, describe the construction of an infiltration gallery.

4. a) Describe the layout of distribution system with advantages and disadvantages for water supply systems.

   b) Determine the settling velocity of a discrete particle having the diameter 0.14mm: specific gravity 2.61 in water. The temperature of fluid is 25°C.

5. a) Explain about the chlorination and its applications in water supply system. What are the affecting factors in chlorination?

b)

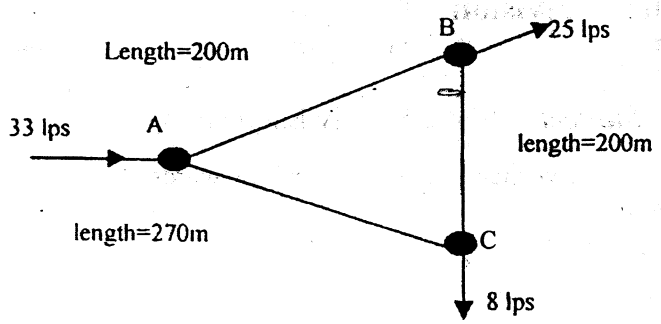

Design the pipes AB, BC and AC for the water distribution network given below. Take Hazen William's co-efficiency as 110 for all the pipes and assume suitable data as required.

Consider RL of points A, B and C are same. The pressure available at A is 15 kg/cm^2 and the minimum pressured required at B and C is 1.5 Kg/cm^2.

6. Write short notes on any four:

a) Break pressure tank
b) Air relief valve
c) Spigot and socket joint
d) WI and concrete pipe
e) River intake

***

65 TRIBHUVAN UNIVERSITY
INSTITUTE OF ENGINEERING
Examination Control Division
2066 Bhadra

Exam.	Regular / Back		
Level	BE	Full Marks	80
Programme	BCE	Pass Marks	32
Year / Part	III / I	Time	3 hrs.

Subject: - Water Supply Engineering

- Candidates are required to give their answers in their own words as far as practicable.
- *Attempt All questions.*
- *All questions carry equal marks.*
- *Assume suitable data if necessary.*

1. a) With a neat sketch, describe the construction of a spring intake.

   b) The water demand of a community is 400m^3/day. The flow in the river in various months of the year is given below. If the river is to be used as a source for water supply system, calculate the capacity of the impounded reservoir.

Month	January	February	March	April	May	June
Inflow (ℓps)	2.40	4.00	5.60	4.80	5.60	6.40
Month	July	August	September	October	November	December
Inflow (ℓps)	7.20	6.40	1.12	0.00	5.60	6.40

2. a) Define rate of demand. Enumerate the different factors affecting the rate of demand.

   b) Calculate the design water demand for the year 2025 for a rural village of Nepal. Use Geometrical method for population forecasting. Census population is:

Year	1961	1971	1981	1991	2001
Population	8500	10050	14000	18400	22800

   Take 1 school with 80 boarders and 300 day scholars. Consider live stock demand also.

3. a) Describe in detail the process of pipe laying of a water supply system.

   b) 700 mℓ of water sample A with pH of 6 is mixed with 300 mℓ of sample B with pH 7 and 500 mℓ of sample C with pH 8. Calculate the pH of the mixture of A, B and C.

4. a) What is filtration? Explain the theory of filtration as used in the purification of water.

   b) In a continuous flow settling tank 20m long and 2.5m deep, what velocity of water would you recommend for effective removal of 0.02mm particles at 25°C? Assume specific gravity of particles = 2.65 and kinematic viscosity of water = 0.01 cm^2/sec.

5. a) What do you understand by sedimentation with coagulation? Explain the different processes involved in sedimentation with coagulation.

   b)

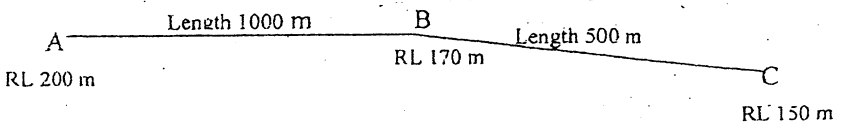

A part of water distribution system is shown in figure below. The average water requirement is 150 ℓpcd and water is distributed only from the point C for the population of 20,000. The service reservoir is located at A. Design pipes AB and BC. The minimum pressure to be maintained is 15m and Darcy's coefficient of friction f is 0.04. Assume peak factor of 3. Calculate velocity of water in pipes AB and BC.

6. Write short notes on any four:

   a) Infiltration gallery
   b) Variation in demand of water
   c) Pressure relief valve
   d) Wholesome water and its requirement
   e) Expansion joint
   f) Break pressure chamber

***